INDIAN SCHOOL AL WADI AL KABIR

DEPARTMENT OF MATHEMATICS (2021 - 2022)

TOPIC: MONEY *(INTRODUCTION)* **WORKSHEET -1**

RESOURCE PERSON: MRS. ZEHRA AHMED

NAME: _____CLASS: II SEC:_____DATE: _____

Read the passage given below.

Money, Money, Everywhere!

Money *helps us buy things we need and want. People earn (to get paid for work done) money by working at all different kinds of jobs. For example: carpenter, doctor, barber, nurse, teacher, fireman and janitor.*

If you have money, you can use it for many things. You can pay bills. You can buy things from malls or shops. You can save it in the bank.

In olden days, there was no money. People exchanged their goods with each other. This was called ***BARTER SYSYTEM****.*

In modern days, we have money in the form of paper ***(notes),*** *metal* ***(coins)*** *and plastic* ***(cards).*** *The notes and coins we use are called* ***Currency.*** *The currency of India is called* ***Indian rupee (INR)*** *symbol -* ₹
The currency of Oman is called ***Omani Rial (OMR/RO)*** *symbol -* ر.ع.

Children get pocket money from their parents or elders. Raj and Hamed are two boys. Hamed is Raj's friend. They get a pocket money every month. Hamed lives in Muscat, he gets 5 ر.ع. *as a pocket money. Whereas Raj lives in Delhi and he gets 500* ₹.

HOW MUCH POCKET MONEY DO YOU GET?

I) Answer the following questions.

Q1. Choose any two community helpers from the passage.

Ans. _____ _____

Q2. What does the term **BARTER SYSTEM** mean?

Ans._____

_____

_____

Q3. Name the three forms of money that we use.

a) _____ b) _____ c) _____

Q4. Which word from the passage means ***to get paid for the job***?

Ans. _____

Q5. Which word from the passage is the opposite of the word ***enemy***?

Ans. _____

II) Fill in the blanks. *Write the answers(b,c) in full form, short form, and symbol.*

a. The notes and coins we use are called_____.

b. Raj's pocket money is_____**(₹).**

c. Hamed's pocket money is_____**(ر.ع.).**

INDIAN SCHOOL AL WADI AL KABIR

DEPARTMENT OF MATHEMATICS (2021 - 2022)

TOPIC: MONEY *(IDENTIFICATION)* **WORKSHEET -2**

RESOURCE PERSON: MRS.ZEHRA AHMED

NAME: _____CLASS: II SEC:_____DATE: _____

I. Identify the currency and write the value.

a. 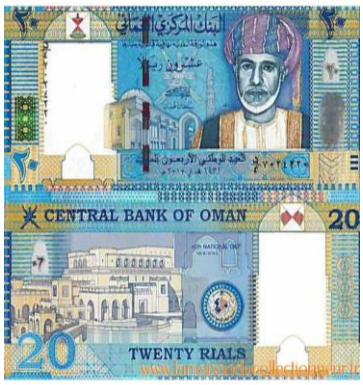	**b.** 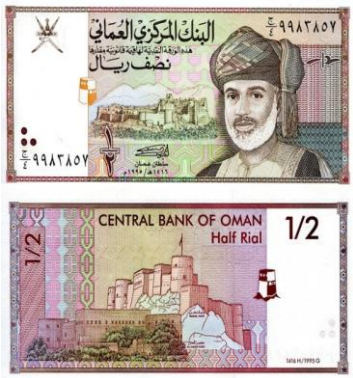	**c.** 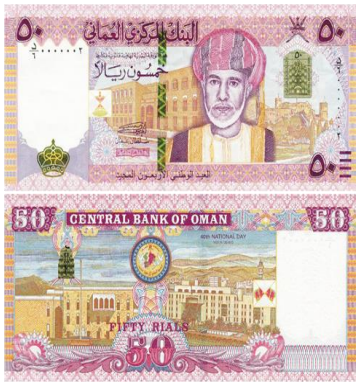

II. Compare the value of the currency using appropriate signs (>, <, =).

a.	**15 Rials**		**1 Rial**
b.	**20 Rials**		**5 Rials**
c.	**20 Rials**		**50 Rials**
d.	**2 Rials**		**2 Rials**
e.	**5 Rials**		**500 baisa**

III. Match the currency to its value.

a.	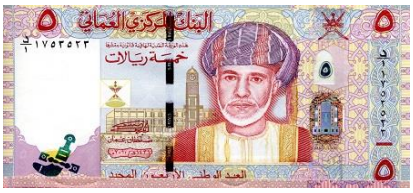	**10 Rials**
b.	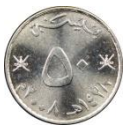	**1 Rial**
c.	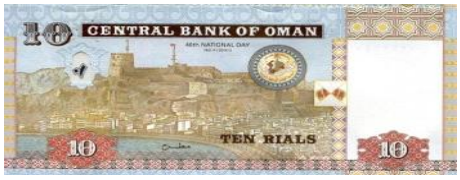	**5 Rials**
d.	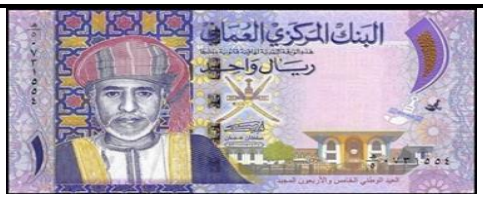	**50 baisa**

IV. Arrange the value of the currency in DESCENDING order.

5 Rials	50 Rials	25 Rials	1 Rial

10 Rials	20 Rials	500 baisa	25 Rials

V. Circle the SMALLEST currency value from the given set.

a.	**100 Rials**	**5 Rials**	**45 Rials**	**1 Rial**
b.	**25 Rials**	**50 Baisa**	**50 Rials**	**10 Rials**

INDIAN SCHOOL AL WADI AL KABIR

DEPARTMENT OF MATHEMATICS (2021 - 2022)

TOPIC: MONEY *(ADDITION)* **WORKSHEET -3**

RESOURCE PERSON: MRS. ZEHRA AHMED

NAME: _____CLASS: II SEC:_____DATE: _____

I. Answer the following.

a.	**How many**	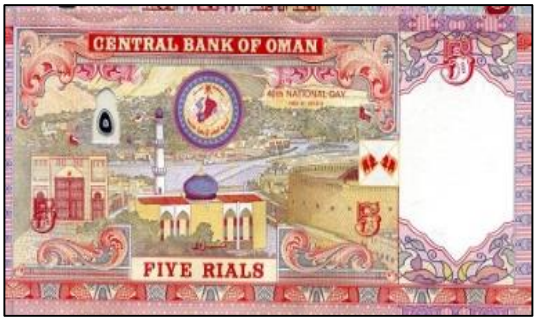	**make 10 Rials? _____**
b.	**How many**	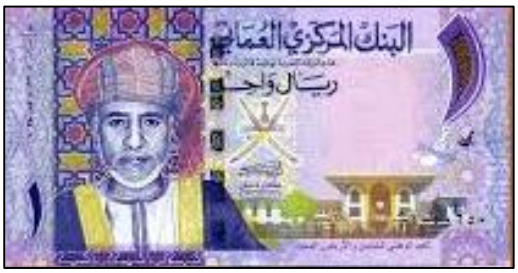	**make 3 Rials? _____**
c.	**How many**	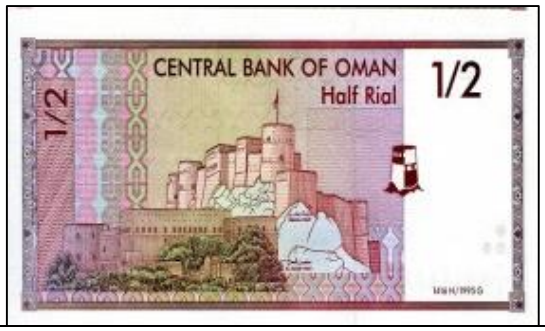	**make 1 Rial? _____**
d.	**How many**	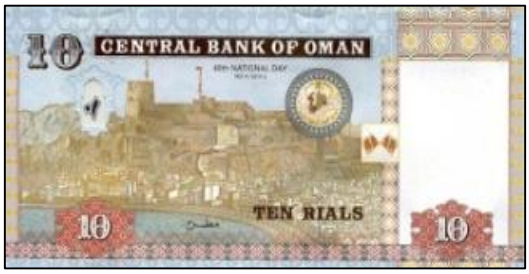	**make 50 Rials? _____**

II.

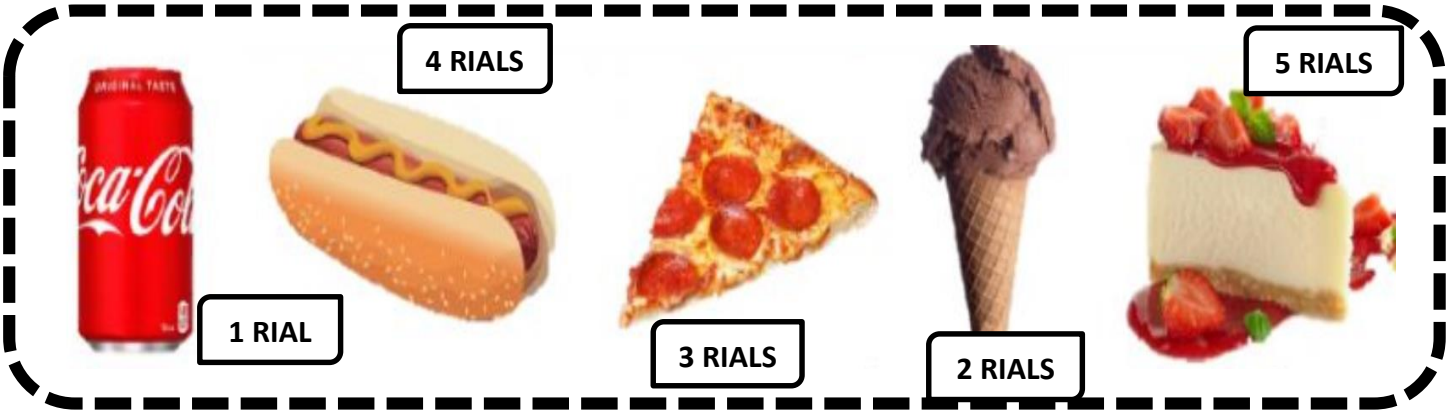

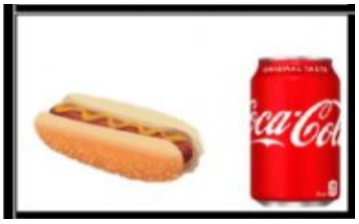

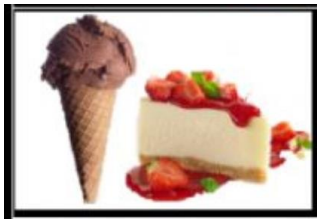

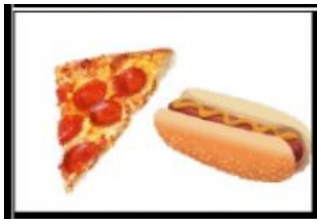

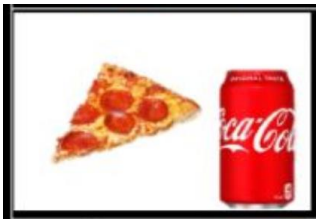

Look at the price given for each item. Add to find the cost of each *combo offer* shown in the set of pictures given below.

_____ + _____ = _____ RO _____ + _____ = _____ RO _____ + _____ = _____ RO _____ + _____ = _____RO

III. Add the following currency values to find the sum.

	6	5	RO
+	2	7	RO
			RO

	7	9	RO
+	1	0	RO
			RO

	3	4	RO
+	1	9	RO
			RO

	5	7	RO
+	2	6	RO
			RO

IV. Arrange and add the currency values to find the sum.

a.

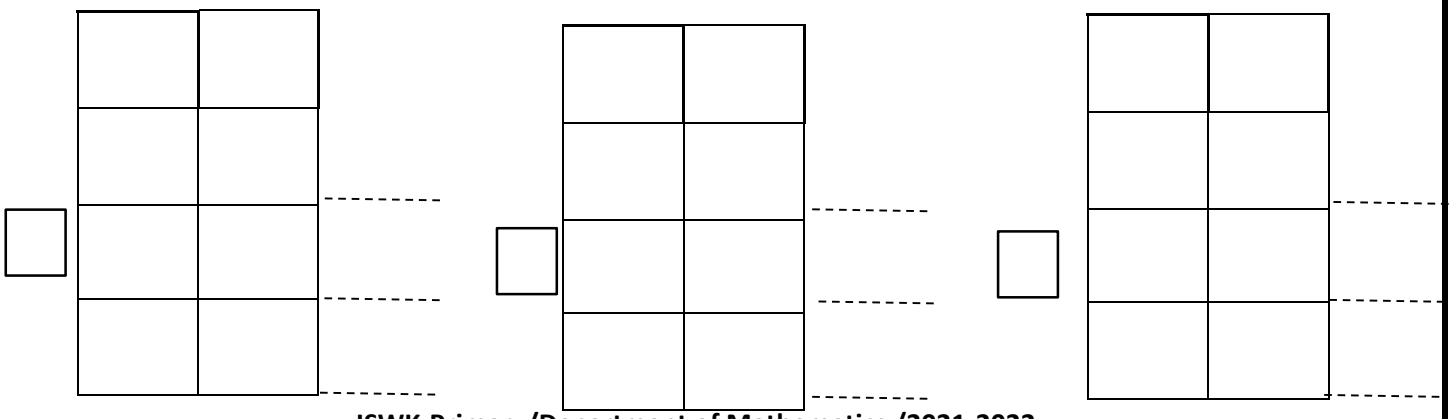

45 RO + 16 RO **b. 35 RO + 45 RO** **C. 28 RO + 13 RO**

INDIAN SCHOOL AL WADI AL KABIR

DEPARTMENT OF MATHEMATICS (2021 - 2022)

TOPIC: MONEY *(SUBTRACTION)* **WORKSHEET -4**

RESOURCE PERSON: MRS. ZEHRA AHMED

NAME: _____ CLASS: II SEC:_____DATE:_____

I.

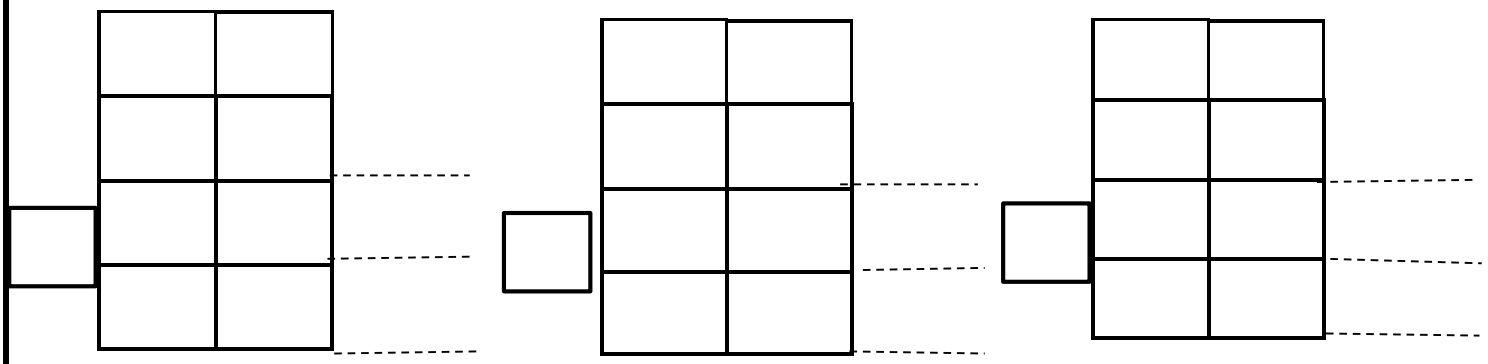

Arrange and subtract the currency values to find the difference.

a. 50 Rials – 10 Rials **b. 27 Rials – 9 Rials** **c. 35 Rials – 15 Rials**

II. Observe the currency values given on the NOTES carefully. Subtract to find the difference.

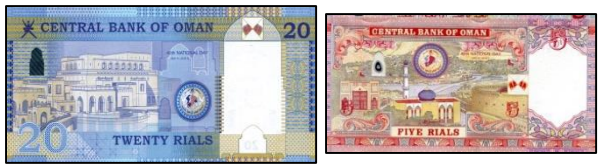

–

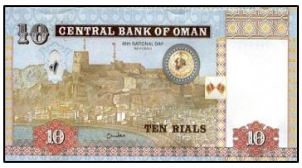

_____ - _____ = _____

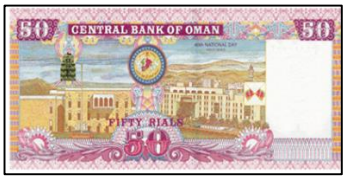

–

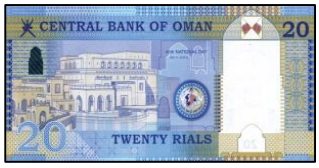

_____ - _____ = _____

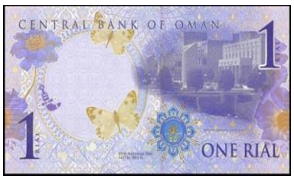

–

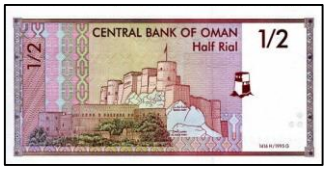

_____ - _____ = _____

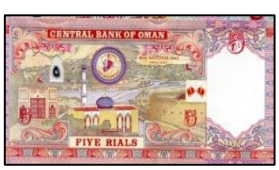

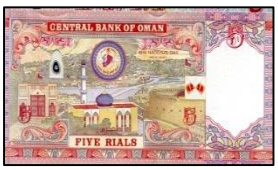

–

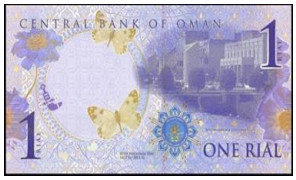

_____ - _____ = _____

III. Buy things using the given money and find the change.

	BUY	TOTAL OMR	PAY	CHANGE RECEIVED OMR
A	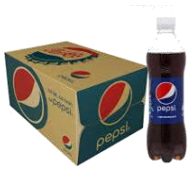 + 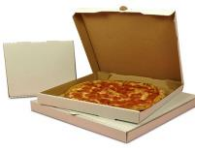 1 Rial 5 OMR		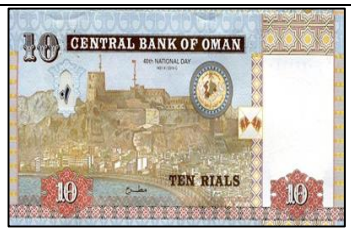	_____
B	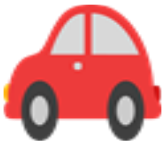 + 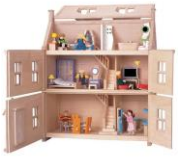 20 OMR 10 Rials		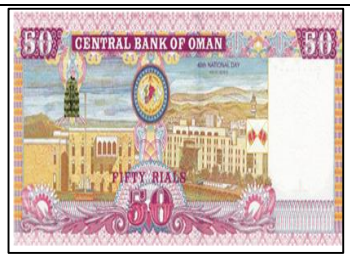	_____
C	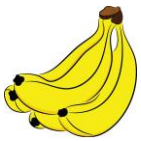 + 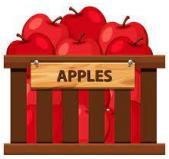 1 RO 1 RO		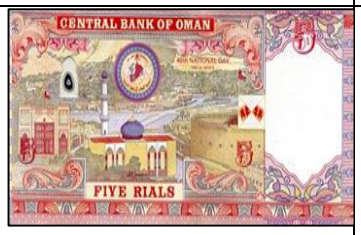	_____
D	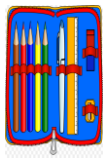 + 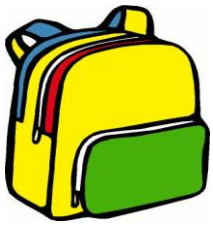 1 RO 12 RO		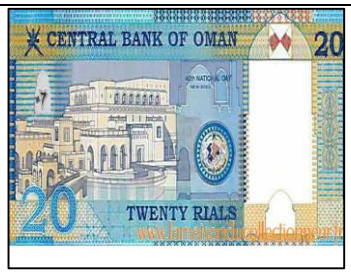	_____
E	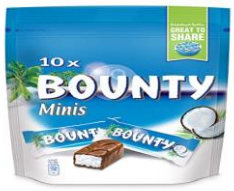 1 OMR		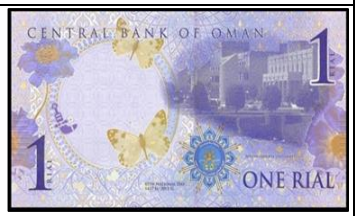	_____

INDIAN SCHOOL AL WADI AL KABIR

DEPARTMENT OF MATHEMATICS (2021 - 2022)

TOPIC: MONEY (STORY SUMS) **WORKSHEET -5**

RESOURCE PERSON: MRS. ZEHRA AHMED

NAME: _____ CLASS: II SEC:_____ DATE: _____

I. Solve the addition stories.

A) *Salman paid 12 Rials for a book and 16 Rials for a bag.*

How much did he spend in all?

Salman spent _____ OMR

			OMR
			OMR
			OMR

B) *Larisha paid 18 OMR for a doll, and Anjal paid 25 OMR for a toy car. How much did they spend altogether?*

They spent _____ RO

			RO
			RO
			RO

C) *Krisha bought mangoes for 15 RO and apples for 16 Ro*

What was the total amount of money she spent?

She spent _____ OMR

			OMR
			OMR
			OMR

II. Solve the subtraction stories.

A) *Nimai had 15 OMR. He bought six balloons for 12 OMR.*

How much money is left with him?

Money left with Nimai = _____ RO

			RO
			RO
			RO

B) *Aleena bought a dress for her doll for 18 OMR.*

She gave the shopkeeper one 20 RO note.

How much change did she get back?

Change Aleena got = _____ OMR

			OMR
			OMR
			OMR

C) *Joann had 15 Rials. She bought a tiffin box for 12 Rials.*

How much money is remaining with her?

Money remaining with Joann = _____ RO

			RO
			RO
			RO

D) *Aarav bought a cricket bat for 46 OMR.*

He gave the shopkeeper one 50 RO note.

How much change did he get back?

Change Aarav got = _____ OMR

			OMR
			OMR
			OMR

INDIAN SCHOOL AL WADI AL KABIR

DEPARTMENT OF MATHEMATICS (2021 - 2022)

TOPIC: MONEY **CHAPTER CHECK-UP W/S**

RESOURCE PERSON: MRS. ZEHRA AHMED

NAME: _____ CLASS: II SEC:_____DATE: _____

I. Circle the BIGGEST currency value from the given set.

a.	**100 Rials**	**5 Rials**	**45 Rials**	**1 Rial**
b.	**25 Rials**	**30 Rials**	**50 Rials**	**10 Rials**

II. Identify the currency and write the value.

a. 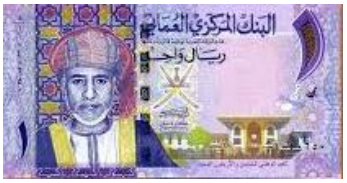	**b.** 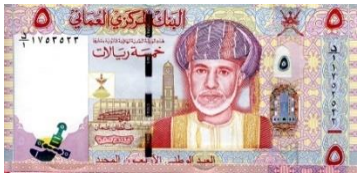	**c.** 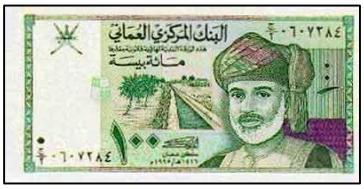

III. Arrange the value of the currency in ASCENDING order.

50 Rials	**5 Rials**	**25 Rials**	**1 Rial**

10 Rials	**20 Rials**	**500 Baisa**	**25 Rials**

IV. Match the currency to its value.

a.	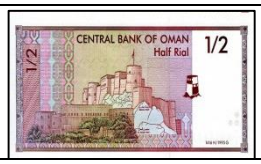	**50 Baisa**
b.	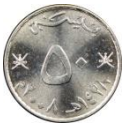	**50 Rials**
c.	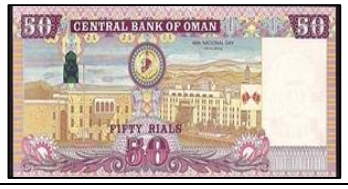	**500 Baisa**

V. Compare the value of the currency using appropriate signs (>, <, =).

a.	**500 Baisa**		**1 Rial**
b.	**10 Rials**		**5 Rials**
C.	**2 Rials**		**2 Rials**

VI. Solve the STORY SUMS.

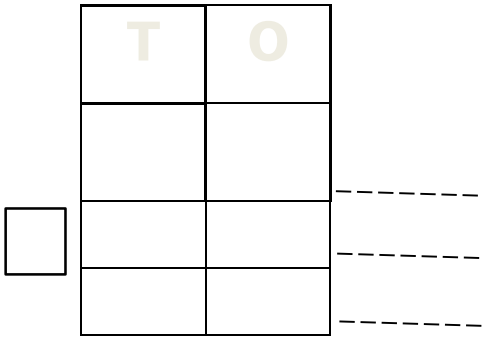

A) *Pearl paid 12 Rials for a cake and 3 Rials for a candle.*

How much did she spend in all?

Pearl spent _____ OMR

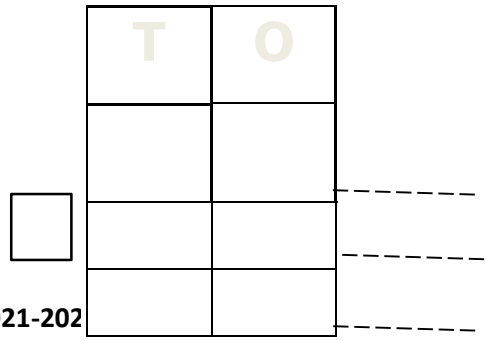

B) *Olivia had 20 Rials. She bought ten toffees for 15 OMR.*

How much money is left with her?

Money left with Olivia = _____ RO